Name _____

Area

10-12 PRACTICE

Find the area of each figure.

1.

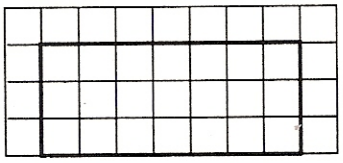

_____

2.

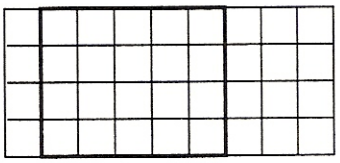

_____

3.

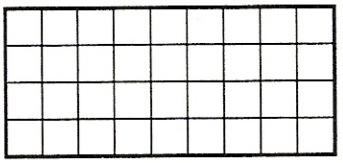

_____

4.

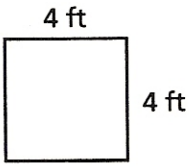

_____

5.

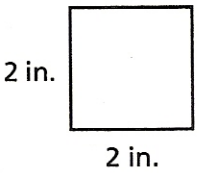

_____

6.

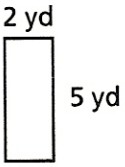

_____

Use graph paper to draw each figure. Tell what the figure is and find the area.

7. length: 5 cm
width: 8 cm

_____

_____

8. length:7 cm
width: 7 cm

_____

_____

9. length: 7 cm
width: 4 cm

_____

_____

Find the area and perimeter of each figure.

10.

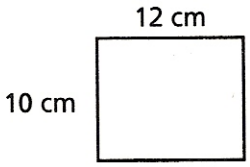

_____

11.

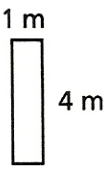

_____

12.

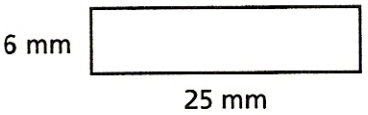

_____

© McGraw-Hill School Division